MSQPS
MATH DEPARTMENT
NEWSLETTER

NOVEMBER EDITION
SY 2023- 2024

8 TIPS ON HOW TO BE GOOD IN MATH

1. Approach your teacher for help
2. Practice makes perfect
3. Focus on the basic math skills
4. Don't skip your homework
5. Make notes and go over with them regularly
6. Relate real-life situations in Math
7. Don't be afraid to ask questions
8. Find your study partner

Welcome back, young mathematicians, to the second edition of our newsletter.

Get ready for another exciting journey through the colorful and imaginative world of math. In this edition, we have prepared a delightful math challenges and puzzles that will make learning math a fun and engaging experience. Let's embark on this math-filled adventure together!

MSQPS LITTLE MATHEMATICIANS

Gr.1A-	Ahmed Yahya Salim Ba Omar
1B-	Raghad Hussain Ali Al-Nadabi
Gr.2A-	Zainab Jawad Amin Al Khaburi
2B-	Abdulaziz Khamis Mohamed Said Al Subhi
Gr.3A-	Yahya Ahmed Mahmood Al Lawati
3B-	Hussain Ali Ahmed Jawad Najwani
Gr.4A-	Al Yaman Hamood Naser Al Buraiki
4B-	Fatima Jawad Ameen Jawad Al Khaburi
Gr. 5A-	Hassan Mohammed Murtadha Al Lawati
5B-	Al Hawra Mohamed Hasan Al Lawati
Gr. 6A-	Abbas Khalifa Hamed Abdullah Al Lamki
6B-	Jude Saud Hilal Al Busaidi

Thrive EDUCATION

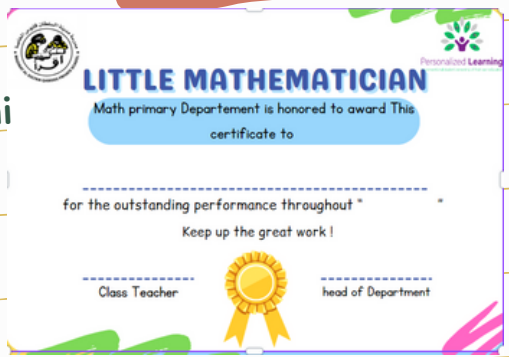
LITTLE MATHEMATICIAN
Math primary Departement is honored to award This certificate to
for the outstanding performance throughout "
Keep up the great work !
Class Teacher
head of Department

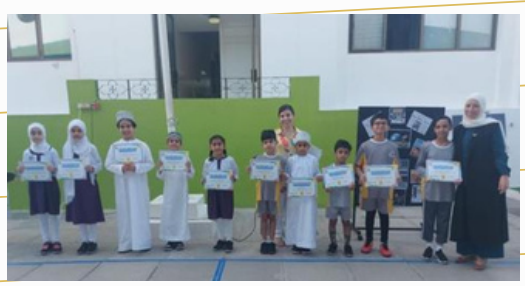

LITTLE MATHEMATICIANS FOR THE MONTH OF SEPTEMBER

MATHS CHALLENGE

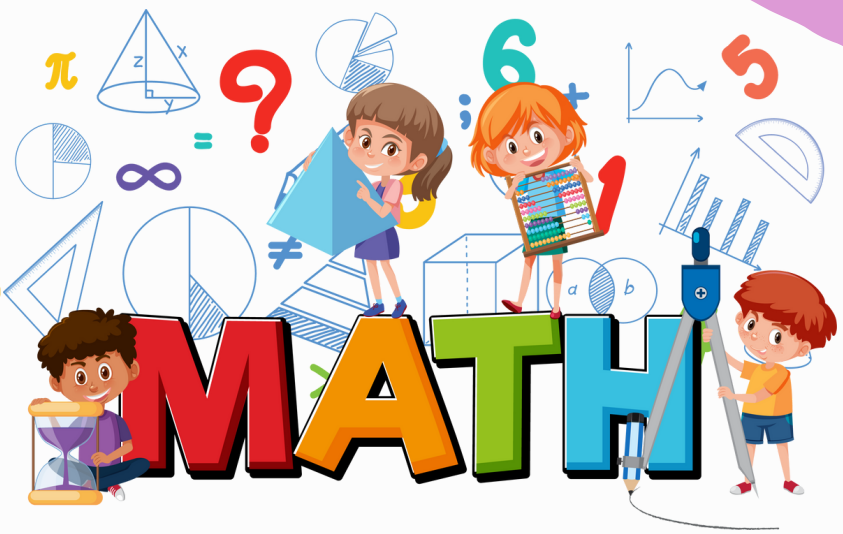

KS3 MATHS CHALLENGE

GUESS THE NUMBER

Guess the number by revealing the clues on the clouds one by one. This will help the children to know about the number properties of a two-digit number.

Click the link below to play the game:

https://www.mindlygames.com/game/decomposing-numbers-to-10-taterz-quiz

KS4 MATHS CHALLENGE

CAPTAIN SALAMANDER CHALLENGE

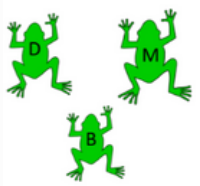

Captain Salamander has 3 pet frogs called Dorris, Borris and Morris. He weighs them to check they are at the right weight. However, the frogs will only be weighed two at a time

Dorris and Borris weigh 12g altogether
Borris and Morris weigh 16g altogether
Borris and Morris weigh 14g altogether
How much does each frog weigh?

GO FIGURE

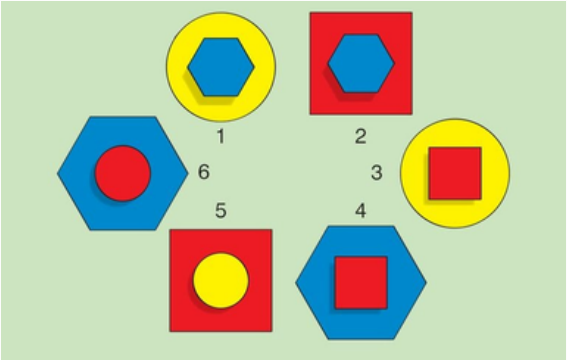

Which figure is not coloured correctly?

PUZZLE TIME!

SAFE CODE

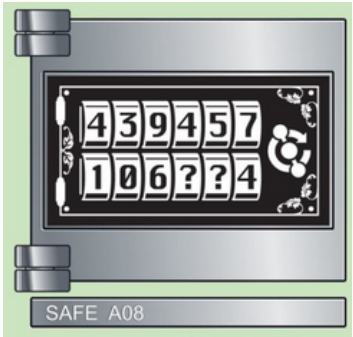

To open this safe, you have to replace the question marks with the correct figures. You can find this figure by determining the pattern behind the numbers shown.

What has your child been doing this month in Math?

Grade 1	Students enjoyed learning about 3D and 2D shapes and they had lots of hands on activities
Grade 2	Students learned about 3D and 2D shapes that have symmetrical lines and they explored new polygons around them (pentagon, hexagon and octagon)
Grade 3	Tally chart and frequency table, Addition, Subtraction, More on addition
Grade 4	Time - Analogue and Digital clock , Converting time to hours and minutes. Time Interval , Reading a calendar
Grade 5	Square and Triangular Numbers, Prime and Composite Numbers, Mode and Median, Adding and Subtracting Including Decimals, Adding and subtracting Positive and Negative numbers
Grade 6	Mode, Median, Mean and Range, Positive and Negative Numbers, Using Letters to Represent Numbers, Quadrilaterals, Circle, Rotational Symmetry

STEM/CLASS PICTORIALS

Click the link below to see this month's activity photos in our department

https://drive.google.com/drive/folders/1vydml9sYgO5398EGudDMVdeNbwFpLRxn?usp=sharing

Reminder for parents

- Practice with your child regularly
- Check your child's bag daily
- Follow-up your child's progress in classera

VALUES OF THE MONTH

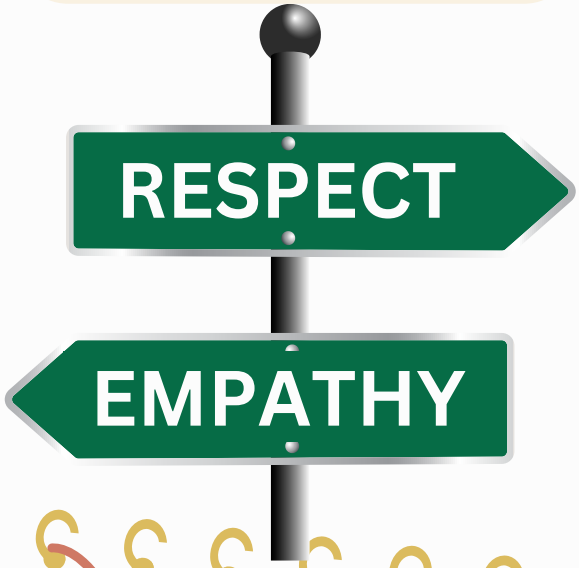

Upcoming Events/Celebrations

5 November- Start of the 2nd Short Test (Gr.5-11)
13 November- World Kindness Day
14 November- End of Short Test (Gr.5-11)
15 November- Sports Day
18 November- National Day
20 November- International Children's Day